001213
PMa. 11

Name _____
Block _____

7.6 Arc Length and Sector Area Worksheet

Find the length of the indicated arc, to the nearest tenth.

1.

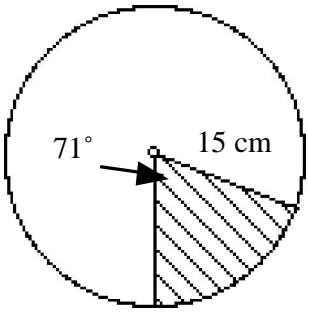

2.

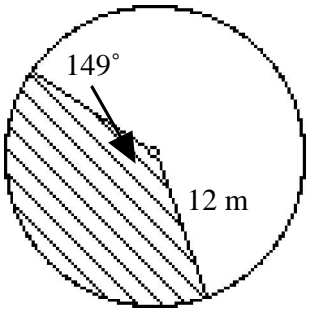

Find the area of the indicated sector, to the nearest tenth.

3.

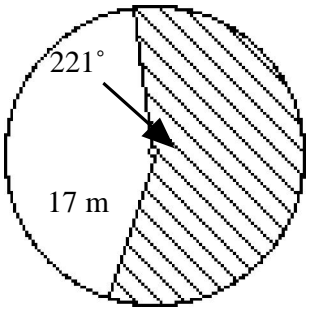

4.

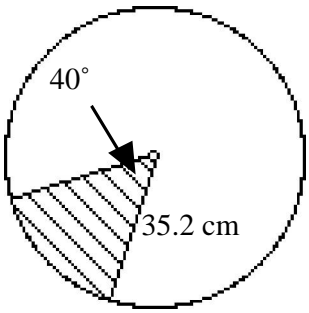

Find the radius. Round the nearest tenth.

5.

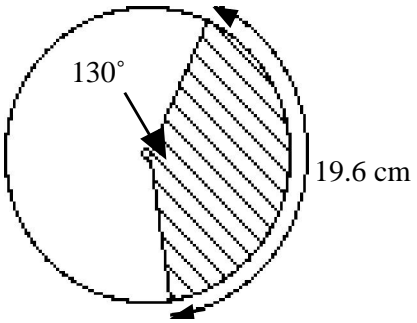

6.

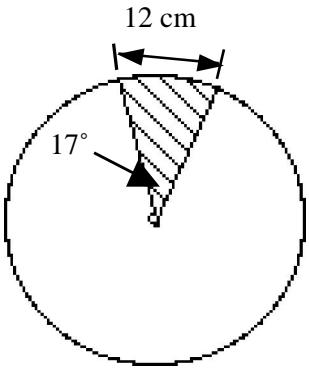

7.

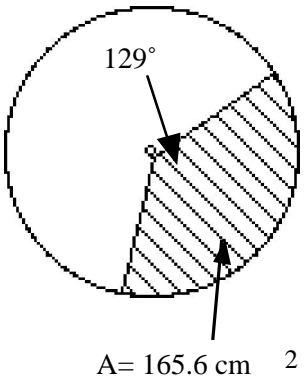

8.

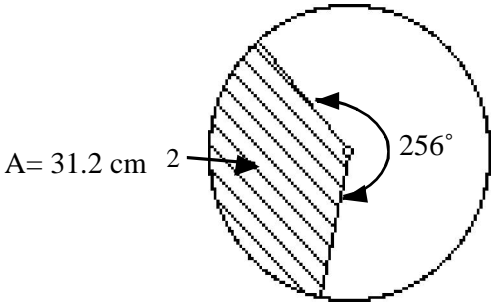

9.

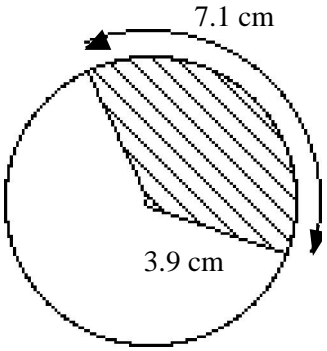

10.

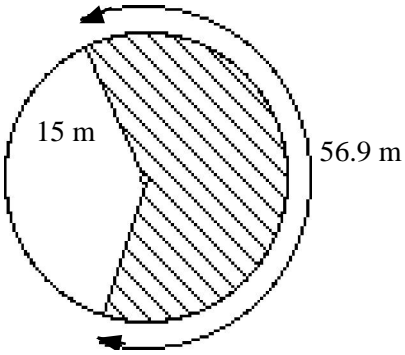

11.

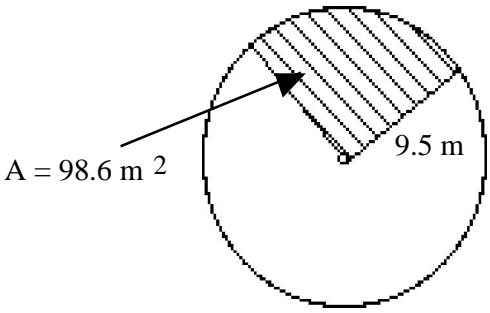

12.

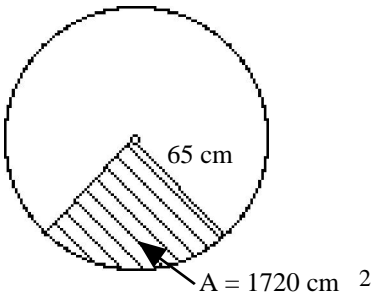

13.

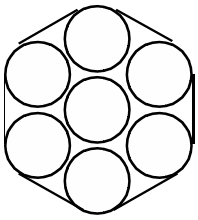

The cross section of seven circular metal rods bound together by a strap is shown. If the diameter of each rod is 1.8 cm, and 2.5 cm of strap is required to fasten the ends of the strap, how long is the strap? Round to the rearest tenth.

14. A rectangular pizza, 40 cm by 60 cm, is cut into 24 square pieces. Two round pizzas, each cut into 12 slices, also give 24 pieces. So that the pizzas are the same size, what must be the diameter of the round pizzas?